Remove Watermark Now

XAVIER SCHOOL, GAMHARIA

3rd Term Exam 2018-19

Class : IV **Sub :-Computer Applications** **F.M. – 60**

Date :- 06-02-2019 **Time :- 2 hrs**

I. Write down the steps required to do the following tasks :- **(2*2=4)**

1. Your Father has asked you to help his driver's son in starting a computer. How will you do it?
2. Write down the steps required to pack your school bag for the next day?

II. Fill in the blanks :- **(1*6=6)**

1. A Folder within a Folder is called _____.
2. _____ + N key combination helps in creating new File.
3. _____ means creating a duplicate copy of the selected File/Folder.
4. To select consecutive group of Files, click on the first file, hold down the _____key and click last file.
5. _____ means shifting a file/folder from its original location (source) to another location (destination)
6. When you delete a file or folder from computer it moves to _____

III. Answer the following questions : - **(2*10=20)**

1. Differentiate between copying and moving a file / folder?
2. What are the different ways of restoring deleted files from the recycle bin?
3. What is an activity?
4. How is Presentation different from a Slide?
5. What is slide layout? Explain.
6. What guidelines should be observed while working in a computer Lab?
7. How can you get rid of unwanted files and folders from your computer system?
8. Write down the steps requires solving the expression: - 50-2*30/15.
9. Solve the expression: - 10+20*3/6.
10. Define the term Placeholder?

IV. Choose the best answer : - **(1*5=5)**

1. _____ shows thumbnail version of each slide.
   a. Slides tab b. slides pane c. outline tab
2. _____ is the founder of World Wide Web.
   a. Tim Berner's Lee b. James Rosling c. Bill Gates
3. To restore all the deleted files to their respective places, _____ button can be used.
   a. Restore all b. Restore all items c. All restore
4. To select non consecutive files and folders, press and hold down the _____ key and click on the files to be copied.
   a. Shift b. Alt c. Ctrl
5. The _____ contains frequently used commands.
   a. Ribbon b. Tab c. Quick access toolbar

pdfelement

Remove Watermark Now

V. Application based questions :- (1*5=5)

1. Suruchi's teacher has asked her to make a Presentation on the sports day, by adding minimum 10 slides in the Presentation .Suggest her how to add slides with colorful text.
2. Raghav has used the Title and content slide layout for his Presentation .Now he wants to change the slide layout. How can he do it?
3. Riya wants to delete some unwanted Files and Folders from the D: drive of her system. Which button will you suggest her to select from the windows explorer to accomplish this task?
4. Sneha has created a folder with the name "projects "for her science project and saved it on her computer. But now she wants to rename it. Help her to do this task.
5. Sujal wants to shift his science project from D: drive to the desktop. Suggest him suitable option to complete the task.

VI. Define the following : - (2*3=6)

1. Recycle Bin
2. Presentation
3. Title Bar

VII. Here are some day to day activities you do before going to school. Put them in proper sequence :- (1*4=4)

1. _____ You wear your shoes say bye to everyone and go to school.
2. ____ You get up with a smile, look at everyone in the home and brush your teeth.
3. _____ you drink some milk.
4. _____ You eat your breakfast and talk to everyone.
5. _____ You wear your uniform and Pack your bag .

pdfelement

VIII. State (TRUE) or (FALSE) :- (1*5=5)

1. You cannot store a Folder inside another Folder. ( )
2. Once created a File cannot be renamed. ( )
3. Shift + Del key combination deletes Files and Folders permanently. ( )
4. Placeholders are the dotted or hatch marked borders that are part of most of the slide layout. ( )
5. You can click on the 'clean the recycle bin' button to delete all the files from your computer system permanently. ( )

IX. Answer in one word : - (1*5=5)

1. The shortcut to create a new File. _____
2. It is the collection of slides arranged in systematic order. _____
3. It contains frequently used commands. _____
4. Shifting Files/Folders from its original location. _____
5. A Folder within a Folder is called. _____

Remove Watermark Now

XAVIER SCHOOL, GAMHARIA

3rd Term Exam 2018-19

Class : IV **Sub :-English Language** **F.M. – 60**

Date :- 04-02-2019 **Time :- 2 hrs**

1) Punctuate the following sentences: **(5)**

a) he lived a noble honest and pious life
b) how do you do
c) well done
d) the teacher said work is worship
e) hindus muslims Sikhs Christians and parsis all live together in india

2) Complete each phrase by putting a collective noun: **(5)**

a) a _____ of cattle
b) a _____ of ships
c) a _____ of sticks
d) a _____ of flowers
e) a_____ of soldiers

3) Fill in the blanks with prepositions: **(5)**

a) He hung the picture ___ the fireplace.
b) There is a new mall ___the street.
c) We enjoyed the picnic ___the beach.
d) There is a girl sitting ___ the sheep.
e) Talwinder is running ___ his new dog.

4) Underline the prepositions in the following sentences: **(5)**

a) He lives along the river bank.
b) The new servant is not fit for anything.
c) Stupid children make fun of everybody.
d) The weary soldiers returned after three months.
e) Is it far from Delhi to Jaipur?

5) Write the Feminine Gender: **(5)**

a) duke
b) peacock
c) bull
d) horse
e) nephew

6) Write the masculine gender: **(5)**

a) hostess
b) madam
c) witch
d) wife
e) nun

pdfelement

Remove Watermark Now

7) Complete the sentences with the present continuous tense of the verbs given in the bracket: (5)

a) They ____ of a Chinese restaurant. (eat)
b) You ____ my time with your chatter.(waste)
c) Hari and Sarita _____ to the party. (go)
d) Why ____ you not ____ this book ? (read)
e) It ____for the last two hours. (rain)

8) Form abstract nouns with the following words. (5)

a) lazy
b) able
c) honest
d) poor
e) real

9) Rewrite the following sentences using nouns and pronouns of the opposite gender: (2*5=10)

a) A widower is one who has lost his wife.
b) The lion killed the daughter of a man.
c) Your aunt warned the maid servants.
d) His nephews and brothers came to see him.
e) The mother had a daughter. She always helped her in her work.

10) Write a letter to your principal requesting him to grant you leave for a week. (giving your own suitable reason) (10)

pdfelement

Remove Watermark Now

XAVIER SCHOOL, GAMHARIA

3rd Term Exam 2018-19

Class : IV **Sub :-English Literature** **F.M. – 60**

Date :- 07-02-2019 **Time :- 2 hrs**

I. Answer these questions:- **(2x6=12)**

a) Why did the California not come to help the passenger on the Titanic?
b) Why did all the passengers not get into the life boats?
c) What was the little Kite afraid of?
d) Why did the Big Kite ask the little Kite to try?
e) Why was the Mayor of Hamelin worried?
f) What were Velu and his neighbours waiting for?

II. Complete the following sentence in your own words? **(5)**

a) The people of Hamelin were angry because _____.
b) The Pied Piper promised to get rid of the rats if _____.
c) The rats followed the Piper when _____.
d) Captain Smith sent urgent message on ship's radio _____.
e) Everyone thought Titanic would never sink and they called her _____.

III. Correct the mistakes and rewrite the sentences **(5)**

a) The Titanic left Southampton on 11 April 1912.
b) The Titanic sank at 2:20 a.m. on 14 April 1912.
c) The Titanic sank on its tenth voyage across the Atlantic Ocean.
d) Mayor of Hamelin paid 500 guilder to the Pipe Piper.
e) All the rate followed the Mayor.

pdfelement

IV. Reference to the Context:- **(3x5=15)**

1) "Just then, a strange person arrived in Hamelin".
   a) Who was the strange person? Describe him briefly.
   b) What did he do soon after?
2) "The people of Hamelin were overjoyed".
   a) Why were the people overjoyed?
   b) How was the Pied Piper responsible for their happiness?
3) Neither the Pied Piper nor the children were ever seen again".
   a) Where did the Pied Piper lead the Children?
   b) Why did he lead the Children away?

V. Write the meanings of the following words. **(8)**

1. Horrified. 2. Guilder 3. Amazed 4. Tranquil
5. Grand 6. Pied 7. Tumbling 8. Iceberg

VI. Give the opposites of the following words. **(5)**

1. Sink 2. Unfortunately 3. Vanished 4. Delight 5. Beloved

VII. Recall and Write the 1st stanza of the poem, **"How the little Kite learned to Fly".** **(10)**

Remove Watermark Now

XAVIER SCHOOL, GAMHARIA

3rd Term Exam 2018-19

Class : IV **Sub :-General Knowledge** **F.M. – 60**

Date :- 14-02-2019 **Time :- 2 hrs**

A. Name their base colours:- **(10x1=10)**

1. Indigo, Prussian, Cobalt _____.
2. Snowy, dove-coloured, Ivory _____.
3. Teal, Olive, emerald _____.
4. Primrose, golden, jonquil _____.
5. Blood, crimson, scarlet _____.
6. Magenta, lavender, mauve _____.
7. Tan, mahogany,khaki _____.
8. Ash,dapple, slate _____.
9. Saffron, jacinthe, nacarat _____.
10. Melanic, sable, charcoal _____.

B. Match the following: **(10x1=10)**

Column A	Column B
1) The first space traveller	a. Neil Armstrong
2) The first Chinese traveller to India	b. Yuri Gagarin
3) The first man on the moon	c. West BengaL
4) Cuba	d. Mauritius
5) Dodo	e. South America
6) Mt. Aconcagua	f. FaHien
7) Dead sea	g. San Francisco
8) Chhau	h. Asia
9) The Golden Gate bridge	i. Goa
10) St. Francis Xavier	j. 20 May1902

pdfelement

C. Answer the following questions: **(10x2=20)**

1. Who created the character Tarzan?
2. Rewrite the proverb correctly--- “home like no place there’s”.
3. Which play by kalidasa features the character Agnimitra?
4. Which poem by kalidasa is based on the dynasty to which Rama from the epic the Ramayana belonged?
5. Who is the author of “The Guide”?
6. Who wrote Vishakha?
7. Where is the Golden Temple situated?
8. Where is the birth place of Lord Krishna ?
9. The art of beautiful handwriting.
10. A disease that affects the liver ?

D. Read the clues and answer the following: **(10x1=10)**

1. An edible fungus that has no chlorophyll and cannot produce its own food .
2. A nut which is regarded as ‘ brain food ’.
3. A green and purple-coloured nut enclosed in a beige- coloured shell.
4. A plant whose oil is an excellent antibiotic.

Remove Watermark Now

5. An animal often referred to as the 'ship of the desert'.
6. The branch of science that deals with plant life.
7. A diseases caused by lack of vitamin c.
8. Rocks and soil suddenly move down the slope of a mountain or hill.
9. River and other water bodies overflow into land.
10. Which instrument is used for measuring body temperature?

E. Fill in the blanks: **(5x1=5)**

1. The _____ trophy is associated with rowing.
2. The _____ cup is associated with hockey.
3. _____is the first badminton player and the first women to win an Olympic silver medal representing India.
4. Sikhism was founded in the fifteenth century by _____.
5. The religious movement known as DIN-E-ILAHI was started by the Mughal emperor_____.

F. Current Affairs:

1. How many circles are there in the flag of Olympic games? **(1)**
2. When was P.V.Sindhu born? **(1)**
3. Write one neighbouring country of India. **(1)**
4. Name any two players of Indian cricket team. **(2)**

pdfelement

Remove Watermark Now

XAVIER SCHOOL, GAMHARIA

3rd Term Exam 2018-19

Class : IV **Sub :-Hindi Language** **F.M. – 60**

Date :- 08-02-2019 **Time :- 2 hrs**

1. सही उत्तर चुनकर खाली स्थानों को भरो –
(5)

{जलचर, ग्रामीण, चिड़ियाघर, सत्यवादी, आलसी }

क) सुमन का कोई काम नहीं होता, वह ----------है l

ख) ---------- में हम तरह- तरह के पशु देख सकते हैं l

ग) मछली पानी में रहती है l वह ---------- है l

घ) मेरे गाँव में कुछ मित्र रहते हैं lवे ----------हैं l

ड.) हरिश्चंद्र सदैव सत्य बोलते थे l लोग उन्हें ---------- --- कहते हैं l

2. शुद्ध शब्द पर गोला लगाओ–
(5)

i. क) प्रसंशा ख) परशंसा ग) प्रशंसा

ii. क) मरख ख) मुरख ग) मूर्ख

iii. क) दुध ख) दूद ग) दूध

iv. क) परिक्षा ख) परीकचा ग) परीक्षा

v.) क) कवि ख) कवी ग) किवि

3. सही उत्तर चुनकर लिखो –
(4)

i. निम्नलिखित शब्दों में से कौन सा शब्द विशेषण है?

क) ईमानदार ख) ईश्वर ग) मै

ii. विशेषण किस शब्द की विशेषता बताते है?

क) संज्ञा और सर्वनाम ख) केवल संज्ञा ग) केवल सर्वनाम

iii. जिस शब्द की विशेषता बतायी जाए वह है -----

क) विशेष्य ख) दो ग) सर्वनाम

iv. मुहावरे विशेष शब्द अर्थ वाले ---------- होते है l

क) वाक्यांश ख) शब्द ग) गुण

4. नीचे दिए गए शब्दों का शुद्ध रुप लिखो –
(6)

क) बहूत ख) तयोहर ग) दात घ)ऐक

ड.) सप्तहिक च) कोशिष

pdfelement

Remove Watermark Now

5. वाक्यों को शुद्ध करके दोबारा लिखो –
(6)

क) आप लोग क्या कर रहा है l

ख) उसने खाना खा लिए l

ग) हम तीन भाई हूं l

6. कोष्ठक में से सही शब्द चुनकर रिक्त स्थान को भरो –
(4)

क) विस्मयादिबोधक चिहन भाव प्रकट करने वाले शब्द के (पहले/ बाद) – ---------- में लगता है l

ख) योजक चिहन दो शब्दों को (जोड़ने /तोड़ने) के लिए लगता है l

ग) पूर्ण विराम वाक्य के (अंत में / पहले) लगते हैं l

घ) अल्प विराम --------- (थोडा रुकने / वाक्य समाप्ति) का संकेत देता है l

7. इनके लिए दो – दो पर्यावाची शब्द लिखो –
(3)

क) धरती ---------- ----------

ख) माता ---------- ----------

ग) आग ---------- ----------

8. नीचे लिखे अव्ययों शब्दों से वाक्य में प्रयोग करो –
(10)

क) अरे ख) आज ग) के साथ

9. निम्नलिखित मुहावरों का अर्थ लिखकर उनका वाक्य में प्रयोग करो –
(10)

क) लोहे के चने चबाना

ख) रात –दिन एक करना

ग) चार चाँद लगाना

घ) अंधे की लाठी होना

ड.) नानी याद आना

10) इनके लिए दो अलग- अलग अर्थ वाले शब्द लिखो –
(5)

क) लाल ख) आम ग) पूर्व घ) वर्ण घ) जग

11. निम्नलिखित विषयों में से किसी <u>एक</u> पर लगभग 80 – 100 शब्दों में अनुच्छेद लिखो –
(9)

क) मेरी प्रिय अध्यापिका

pdfelement

Remove Watermark Now

ख) खेल और स्वाथ्य
ग) मेरा प्रिय त्योहार

pdfelement

Remove Watermark Now

XAVIER SCHOOL, GAMHARIA

3rd Term Exam 2018-19

Class : IV **Sub :-Hindi Literature** **F.M. – 60**

Date :- 13-02-2019 **Time :- 2 hrs**

1) □□□□□ □□□□□□ □□ □□□□□□□□ □□□□□:- 5

(□)□□□□□□ (□)□□□□□□□□ (□)□□□□□□□ (□)□□□□□□□□ (□)□□□□□□

2) □□□□ □□□□□ □□□□:- 5

(□) □□□□□□□□□□□ □□ □□□□□ □□□□ .....□□ |

(□) □□□□ □□□ .....□□□□ □□□□ □□□□ □□ |

(□).....□□ □□□□□ □□□□□□□□□□ '□□-□□-□□' □□ □□□□ □□ |

(□).....□□□□ □□ □□□□□□ □□□□□□□ □□ |

(□) □□□□□□□□□ □□ □□□□□ □□ □□□□ □□□□□ □□ □□□ .....□□□□ |

3) □□□□□ □□□□□□ □□ □□□ □□□□□ □□□□□:- 5

(□) □□□□□ - (□)□□□□□□□□ - (□)□□□□ - □)□□□ -

(□) □□□□□□□ -

4) □□□□□ □□□□□□□□ □□ □□□□□ □□ □□□□□ □□□ □□□:- 10

(□)□□□ □□ □□□□□ □□□□ □□?

(□)□□□□□□ □□□□□□□□□ □□□ □□□□ □□□□□ □□ ?

(□)□□□□□□□ □□□ □□?

(□)□□□□ □□ □□ □□□□ □□□□□□ □□ □□□□□ □□□□□ □□ □□□□ □□□□ □□□□□ □□□□ ?

(□)□□□□ □□ □□ □□□ □□□□□□ □□□ □□□□-□□□□ □□□ ?

(□)□□□□□ □□□□ □□□ □□ ?

(□)□□□□ □□ □□□ □□□ □□□ □□□□□□□□ □□?

(□)□□□□ □□□□ □□□□ □□□□ □□?

(□)□□□□ □□ □□□□ □□□□ □□□ □□□□□ □□ □□?

(□)□□□□ □□□ □□?

5) □□□□□ □□□□□□□□ □□ □□□□□ □□ □□ □□ □□ □□□□ □□□□□□□ □□□ □□□:- 20

(□)□□□□ □□ □□□□ □□□□ □□?

(□)□□□□ □□□□ □□□□ □□□?

pdfelement

Remove Watermark Now

(□)□□□□ □□ □□□□□□□□□□□ □□□ □□□□ □□□ □□□□ □□□□□□ □□□□□ □□□?
(□)□□□□ □□□□□ □□□□ □□□□ □□ □□□ □□□□□□□□□ □□□□□□□ □□□□ □□?
(□)□□□□ □□ □□□□ □□□□ □□□□□□□□□ □□□□□ □□□?
(□)□□□ □□□ □□□□□□□□□□ □□ □□□□ □□□□ □□□□ ?
(□)□□□□□ □□ □□□□ □□□□ □□□□ □□□ □□□□?
(□)□□□□ □□□ □□□-□□□ □□ □□□□□□ □□ □□□□□□□ □□□□ □□?
(□)□□□□ □□ □□□ □□□□□ □□□□ □□□ □□□□ □□□□□ □□□□ □□□?
(□)□□□□ □□ □□□□□□ □□□□ □□□□□ □□□□ □□□□ □□ □□□ □□□□□□□□□ □□□□□□□ □□□□
□□ ?

6) □□□□□ □□□□□□ □□ □□□□□□□ □□□□□□ □□□□□□**:-**

5

(□)□□□□□□ - (□)□□□□□ - (□)□□□□ - (□)□□□□ - (□)□□□□□ -

7) □□□□□ □□□□□□ □□ □□□□□□□ □□□ □□□□□□ □□□□**:-**

5

(□)□□□□□□□ (□)□□□□□□□□□ (□)□□□□□□□ (□)□□□□□□□ (□)□□□□

8) □□□□□ □□□□□□□:-

5

□□□□□□□ □□□ □□□□□ □□□ □□ □□□□□□ □□□□ □□ □□□□□□ □□ □□□□ □□□□ □□ | □□ □□□ □□□□□ □□ □□□□□□ □□□□□□ □□ □□□□ □□□,□□□□□□ □□□-□□□□□ □□□□-□□□□ □□□□□ □□□,□□□□□ □□□ □□□□ □□□ □□□□□ □□□□ □□,□□□ □□□ □□□□ □□ □□□□ □□ □□□□□ □□□□ □□ □□□□□ □□ □□□□□ □□□ □□□□ □□ □□□□ □□ |□□□□-□□□□ □□□□□□ □□ □□□□□ □□□ □□□□□ □□□□ □□□ | □□□□□ □□□ □□□ □□□□□□□ □□ □□□□ □□ □□□□□□ □□□ □□□□ | □□□□ □□ □□□□□ □□ □□□□□ □□ □□□ □□□□ □□□□ □□ |
□□□□□ □□□□□□□□□ □□ □□□□□ □□□ **:-**

(□) □□□□□□□ □□□ □□□□□ □□□ □□ □□□□□□ □□□□ □□□□ □□□□ □□ ?
(□) □□□□□ □ □□□□ □□ □□□□ □□□□ □□?
(□) □□□□□ □□□ □□□ □□□□□ □□□ □□□□□ □□□□ □□□?
(□) □□□□-□□□□ □□□□□□ □□ □□□□□ □□□ □□□□□ □□□□ □□?
(□) '□□□□' □□ □□ □□□□□□□□□□□ □□□□ □□□□□ |

pdfelement

Remove Watermark Now

XAVIER SCHOOL, GAMHARIA

3rd Term Exam 2018-19

Class : IV **Sub :-Moral Science** **F.M. – 60**

Date :- 15-02-2019 **Time :- 2 hrs**

Q1. Answer the following questions:. **(5*9=45)**

i. What are the simple steps you can follow to help someone who is hurt?
ii. What should we do to help someone who is seriously injured?
iii. What will you do when someone has jammed their finger in a door?
iv. What will you do when someone suddenly feel fainted?
v. Mention three situations when you feel nervous.
vi. How do you feel when you are left out by your friends?
vii. What do you mean by positive feeling? Give 5examples
viii. What do you mean by negative feeling? Give 5examples
ix. How should you behave when you have an unpleasant feeling like jealousy or anger?

pdfelement

XAVIER SCHOOL, GAMHARIA

3rd Term Exam 2018-19

Class : IV **Sub :-Moral Science** **F.M. – 60**

Date :- 15-02-2019 **Time :- 2 hrs**

Q1. Answer the following questions:. **(5*9=45)**

i. What are the simple steps you can follow to help someone who is hurt?
ii. What should we do to help someone who is seriously injured?
iii. What will you do when someone has jammed their finger in a door?
iv. What will you do when someone suddenly feel fainted?
v. Mention three situations when you feel nervous.
vi. How do you feel when you are left out by your friends?
vii. What do you mean by positive feeling? Give 5examples
viii. What do you mean by negative feeling? Give 5examples
ix. How should you behave when you have an unpleasant feeling like jealousy or anger?

Remove Watermark Now

Q2. Complete the prayer:. **(5)**

Thank you Lord,_____
Teach me,_____,_____,
With feelings both_____
Let me do all that I should.
_____and teach me to be
_____you have given me.

Q3. Fill in the missing letters:. **(5)**

i. Ch__ ___r f___ l
ii. Th___ ___l l___d
iii. Bl__ ___ ___f u l
iv. De__ ___ ___ ___ t e d
v. Pl__ ___ ___ e d

Q4. Draw an object that tells you something about God and write down its special meaning for you. **(5)**

pdfelement

Q2. Complete the prayer:. **(5)**

Thank you Lord,_____
Teach me,_____,_____,
With feelings both_____
Let me do all that I should.
_____and teach me to be
_____you have given me.

Q3. Fill in the missing letters:. **(5)**

i. Ch__ ___r f___ l
ii. Th___ ___l l___d
iii. Bl__ ___ ___f u l
iv. De__ ___ ___ ___ t e d
v. Pl__ ___ ___ e d

Q4. Draw an object that tells you something about God and write down its special meaning for you. **(5)**

Remove Watermark Now

XAVIER SCHOOL, GAMHARIA

3rd Term Exam 2018-19

Class : IV **Sub :-Mathematics** **F.M. – 60**

Date :- 11-02-2019 **Time :- 2 hrs**

A. Fill in the blanks:- **(10X1=10)**

1. A rectangle has _____ sides and _____ vertices.
2. A cube has _____ faces and _____ vertices.
3. A cylinder has _____ flat faces.
4. A cuboid has _____ sides.
5. All the sides of a _____ are equal.
6. A polygon made of three line segments is called a _____.
7. Diameter is the _____ chord of the circle.
8. A _____ has one end point.

B. Write true or false:- **(10X1=10)**

1. A line segment has two end points.
2. A ray has a fixed length.
3. Parallel lines meet in a point.
4. Radius is also a chord of the circle.
5. Opposite edges of a table are parallel.
6. Every chord passes through the centre of the circle.
7. All the quadrilaterals are squares.
8. Wall of a building is perpendicular to the ground.
9. Two rays can be parallel.
10. A point has no length no breadth and no thickness.

C. Find the perimeter of each of the following:- **(4X2=8)**

1. A Triangle whose sides are 4cm, 3cm and 2cm.
2. A Triangle whose sides are 8cm, 5cm and 4cm.
3. A Square whose side is 4cm.
4. A Rectangle whose length is 8cm and breadth is 2cm.

D. Find the area of each of the following:- **(5X3=15)**

1. A Rectangle whose length=8cm, breadth=6cm.
2. A Rectangle whose length=112m, breadth=85m.
3. A Rectangle whose length=1m5cm, breadth=90cm.
4. A Square whose side is 20cm.
5. A square whose side is 1cm2mm.

pdfelement

Remove Watermark Now

E. Draw the reflections of the following :- **(2x1=2)**

(1) 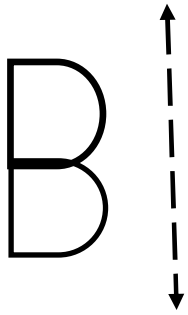

(2) 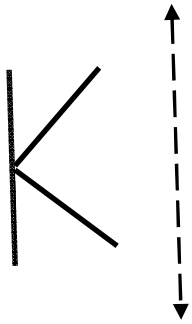

F. Complete the patterns:- **(5)**

1. 9A1, 8B2, 7C3, _____, _____, _____.
2. 51, 56, 61, 66, _____, _____.

G. Complete the following table :- **(5)**

Radius	5 cm	------cm	------m	7 cm	25 cm
Diameter	-----cm	16 cm	6 m	------cm	------cm

pdfelement

H. Draw a circle with the help of compass and label it by showing its radius, chord, diameter, centre and circumference. **(5)**

Remove Watermark Now

XAVIER SCHOOL, GAMHARIA

3rd Term Exam 2018-19

Class : IV **Sub :-Social Studies** **F.M. – 60**

Date :- 05-02-2019 **Time :- 2 hrs**

I. Fill in the blanks. **(10)**

a) A place where we cannot blow horns is known as the_____.
b) We all share and cherish the story of our_____movement.
c) The Gandak is a tributary of river_____.
d) The Brahmaputra enters _____near Dhubri.
e) Vijayawada is the largest city on the river_____.
f) _____is the most important crops of Chattisgarh.
g) A _____is a fertile place in desert.
h) Dispur is the capital of_____.
i) Pongal is celebrated in_____.
j) Tamil Nadu is famous for_____.

II. Match the following:- **(5)**

a) sarson ka saag	West Bengal
b) Idli dosa	Punjab
c) rasogulla	Tamil Nadu
d) onam	Kashmir
e) phirans	Kerala

III. Write true or false. **(6)**

a) Ghagra is a common dress of Punjab . ____
b) Holi and Bsasantt Panchmi are the festival of spring. ____
c) No one can live without water. ____
d) The Bhilai Steel Plant is in Karnataka. ____
e) Raja Jaimal was a founder of Jaipur. ____
f) Sun rises earliest in Assam. ____

IV. Choose Correct answer. **(5)**

i. Which is India's largest salt lake?
a. Woolar lake b. Sambhar lake c. Chilika lake

ii. Which is the only hill station of Rajasthan?
a . Chittor b. Mount Abu. c. Udaipur

iii. Which river is regarded as Dakshin Ganga?
a. Godavri b. Krishna c. Kaveri

iv. The life line of Madhya Pradesh is___
a. River Yamuna b. River Narmada c. River Mahanadi

v. Baisakhi is celebrated in___
a. Punjab b. Rajasthan c. Bihar

pdfelement

Remove Watermark Now

V. Answer the following questions. (any five) (5x4=20)

a) What is your role as an individual to make earth a better place to live in?
b) Give two causes and effects of water pollution?
c) What do you understand by term "Unity in diversity" in India's context?
d) Describe the food habits of Indians.
e) Write the name of five tributaries of river Indus.
f) Why do rivers of the Deccan plateau flow from west to east? Where do they fall into?
g) How does noise pollution affect our lives? Write four points.

VI. Define the following:- (4)

a) Pollution
b) Diversity
c) Tributary
d) Irrigation

VII. Answer the following question in short (5x2=10)

a) Name the origin of river Brahmaputra.
b) Mention two Indian national festival.
c) What do men wear in villages?
d) What is Bengaluru famous for?
e) Name the three main ranges of Himalayas.

pdfelement

Remove Watermark Now

XAVIER SCHOOL, GAMHARIA

3rd Term Exam 2018-19

Class : IV **Sub :-Sanskrit** **F.M. – 60**

Date :- 05-02-2019 **Time :- 1½ hrs**

1. नीचे दिए गए वाक्यों को हिन्दी में अनुवाद करें । 10

(क) ए□: मम पाठ□ाला (ख) सा □□□□□□□□ अस्ति

(ग) सा पाठयति (घ) ता बालिकाः सन्ति

(ङ) एताः □□□□□□□□ गच्छन्ति

2. परस्परमेलनं कुरूत – 5

(क) एतत वनम् अस्ति।	अत्र छात्रा क्रीड़न्ति
(ख) एषः विद्यालयः अस्ति।	सा नृत्यति
(ग) एषः पादपः अस्ति।	अत्र वृक्षाः सन्ति
(घ) एतत क्रिड़ाक्षेत्रम अस्ति।	अत्र छात्राः पठन्ति
(ङ) एषा कन्या अस्ति।	अत्र पुष्पाणि विकसन्ति

3. उचित क्रियापदेन मेलयत – 6

(क) सः खादति
पठन्ति
हसति
चलति
गच्छन्ति

(ख) ते हसन्ति

4. वाक्यानि बहुवचने परिवर्तयत – 5

(क) छात्रः चलति।

(ख) एषः बालः अस्ति।

(ग) सा कन्या अस्ति।

(घ) सः हसति।

(ङ) एषः महिला नृत्यति।

5. उचित सर्वनामपदं रिक्तस्थाने लिखत – 6

{ सः , ते , सा , ताः , तत् , तानि }

(क) ..... प्रस्तरखण्डानि सन्ति।

(ख) ..... घटः अस्ति।

(ग) ..... लताः अस्ति।

(घ) ..... पुष्पम् विकसति।

(ङ) ..... मालाः सन्ति।

(च) ..... जनाः भ्रमन्ति।

6. □□□□□□ निर्माण कुरूत – 6

pdfelement

Remove Watermark Now

□□, □□, □□, □□□, □□□, □□□□

(क) काकः वनम् गच्छति।
(ख) बालिका नमन्ति।
(ग) तानि प्रस्तरखण्डानि सन्ति।
(घ) काकः जलम् पश्यति।
(ङ) नराः भ्रमन्ति।
(च) कन्या नृत्यति ।

7. उचित धातुरूपेण वाक्याणि पुरयत – **5**

(क) काकः ..... (कूज्)
(ख) शशकः ..... (धाव्)
(ग) चटकाः ..... (कूज्)
(घ) बालाः ..... (खेल)
(ङ) सिंहः ..... (गर्ज)

8. आम /नहि पदेन उत्तरत – **10**

(क) शिक्षकः पठति ..... ।
(ख) शिक्षिका पाठयति ..... ।
(ग) विभा आंग्ल–पुस्तकं पठति ..... ।
(घ) धाविका धावन्ति ..... ।
(ङ) शिक्षिका लिखन्ति ..... ।

pdfelement

9. वचन लिखें – **6**

एकवचन	द्विवचन	बहुवचन
पठति	.....	....
पठसि	.....	....
पठामि	.....	.....

10. सफाई पूर्वक कार्य करने हेतु **1**

Remove Watermark Now

XAVIER SCHOOL, GAMHARIA

3rd Term Exam 2018-19

Class : IV **Sub :-Science** **F.M. – 60**

Date :- 12-02-2019 **Time :- 2 hrs**

Instruction:

Students are expected to write only answers.

I. Give one word for the following. **(10)**

1) The force with which a magnet attracts certain materials.
2) These surfaces have less friction.
3) A force that brings things near you.
4) Friction acts in this direction to that of the motion of an object.
5) A force that moves things away from you.
6) Push or pull exerted on an object.
7) This shape helps an aeroplane to move at a very high speed.
8) These are used to reduce noise in machines.
9) The force of the earth that pulls object towards itself.
10) The force exerted when one object comes in contact with one another.

II. Fill in the blanks. **(10)**

1) _____ will only exist when two bodies interacts with each other.
2) Friction can be both a friend and a _____.
3) _____ surfaces such as ice and glass have less friction.
4) Friction comes into play whenever there is _____.
5) Some vehicles, such as aeroplanes, have _____ bodies which helps them to move at a very high speed and reduce the effects of _____.
6) The force with which a magnet attracts certain materials, such as iron, _____ and _____, is called magnetic force.
7) Football players have _____ on shoes.
8) The swimsuit of the swimmers _____ the shark's smooth skin.

III. State true or false. **(5)**

1) Friction can cause noise in machines. _____
2) The force of the Earth that pulls objects towards itself is called magnetic force. ____
3) A magnet attracts plastic. ____
4) Friction is a non-contact force. ____
5) Grease can be used to reduce friction in machines. ____

IV. Define the following. (Any two) **(2.5 *2=5)**

(a) Muscular force (b) Contact force (c) Force (d) Gravitational force

V. Answer the following questions. **(10*3=30)**

1) How many types of forces are there? Name them.
2) What a force can do?
3) Name any two substances that can help you to reduce friction. Where are they helpful?
4) What do you mean by 'wear and tear'?

pdfelement

Remove Watermark Now

5) What is muscular force?
6) Write any three uses of friction.
7) How can you reduce friction? Explain.
8) Mention any three difficulties caused friction.
9) Differentiate between push and pull.
10) With the help of a diagram show magnet attracts iron nails due to magnetic force.

pdfelement