Remove Watermark Now

XAVIER SCHOOL, GAMHARIA

1st Term Exam 2018-19

Class : IV **Sub :-Computer Applications** **F.M. – 60**

Q1) Answer in one word :- **(1*5=5)**

1. A computer can understand only 2 states 0 and 1. They are :-
2. The other name of Flash drive :-
3. Where are Undo and Redo buttons located :-
4. Write the key combination to save a document in Microsoft word:-
5. When you right click on any icon, a popup menu appears, which is called:-

Q2) Answer the following :- **(2*5=10)**

1. Describe the steps required for setting the date and time in windows?
2. What is Taskbar? What are its various sections?
3. List any 3 uses of Word Processing software?
4. What do you understand by editing? How can you insert text in a document?
5. What is snapping?

Q3) Multiple choice questions :- **(1*5=5)**

1. Which key combination will you use to close a document?
   a. Ctrl+W b. Shift + end c. Ctrl + A
2. Write the shortcut key for Undo command?
   a. Ctrl + Y b. Ctrl + U c. Ctrl + Z
3. Which folder holds the deleted files/ folders in a computer?
   a. Recycle bin b. Computer c. Document
4. The full form of GUI is _____
   a. Graphical user interface b. Geometrical user interface
   c. Graphical unified interface
5. Internal memory is also known as :-
   a. Main memory b. Primary memory c. Both a and b

pdfelement

Q4) Write short notes on :- **(2*5 =10)**

1. Multimedia card
2. Document Icons
3. Recycle bin
4. Thesaurus feature in Microsoft word
5. ROM

Q5) Draw a diagram on topic '**TYPES OF MEMORY** '? **(1*3=3)**

Remove Watermark Now

Q6) Application based question :- **(1*5=5)**

1. Raman has made a project, but he does not know how to check the spelling and grammar mistakes in a document. What steps will you suggest him to accomplish the task?
2. Sonam added a paragraph in her document but her teacher asked her to delete it. How will you help her in completing the task?
3. Ridhima wants to customize the windows setup. Suggest her the option which she can select from the context menu?
4. Sumit uses paint program quiet frequently. Where should he place the icon of this program so that he can quickly open it with a single click?
5. Raghav wants to copy 3 movies on a disk and wants to see them at his place. Which device will you suggest him to copy all the movies?

Q7) Fill in the blanks :- **(1*10=10)**

1. The data which we put into the computer is processed by _____.
2. The information in the computer is stored in the form of _____ digits.
3. The _____ is a long horizontal bar present at the bottom of the screen.
4. Battery status can be seen on the taskbar in the _____ area.
5. A _____ icon has a small jump arrow on its lower left corner.
6. To customize the desktop, right-click on the blank area and select the _____.
7. The middle section of the Taskbar is known as _____.
8. The _____ option provides a list of synonyms and antonyms.
9. Incorrectly spelt words can be seen with a _____ wavy line under them.
10. The shortcut key combination to open a document in Microsoft word is _____.

pdfelement

Q8) Write the difference between :- **(2*3=6)**

1. Undo and Redo
2. Taskbar and Quick launch bar
3. DVD and CD

Q9) Match the following :- **(1*6=6)**

1. External memory	a. Information stored temporarily
2. Blu- Ray disk	b. Secondary memory
3. DVD	c. 128 GB
4. RAM	d. 4.7 to 17 GB
5. Ctrl + A	e. Copies text from one place and pastes it.
6. Ctrl+C, Ctrl+V	f. Selects the entire text

Remove Watermark Now

XAVIER SCHOOL, GAMHARIA

1st Term Exam 2018-19

Class : IV **Sub :-English Language** **F.M. – 60**

1. Complete these sentences with suitable predicate . **(5)**

a) The earth……
b) The sheep……..
c) Gandhiji …….
d) The village schoolmaster……..
e) Aman…….

2. Fill in blank with suitable collective nouns . **(5)**

a) We saw a …..…of cattle in the field .
b) An …… consists of soldiers and commanders.
c) Our…… won the match .
d) A…… of bees flew out of the hive .
e) The old man asked his sons to bring him a….. of sticks .

3. Circle the correct adjective from the ones given in the brackets . **(5)**

a) These mangoes have a (delicious , faint , delicate) flavour .
b) A lion is a (fierce , small , timid) animal .
c) As he fell the child gave a (deep , full , shrill) cry .
d) Good meat should be (rough, fresh , stale)
e) The smell of onions is (old, strong , attractive)

4. What qualities are associated with these animal . **(5)**

a) the ……..ass
b) the …… bat
c) the ……bee
d) the…….peacock
e) the ……..lamb

5. Rewrite the following sentence using the adverb in brackets in its proper place . **(5)**

a) He has deceived any person. (never)
b) She has arrived . (just)
c) He is late for school . (often)
d) The film was good . (fairly)
e) He visits his grandfather . (rarely)

6. Fill the blanks with interrogative pronouns . **(5)**

a) ……is the matter?
b) …….did you give my message to?
c) ……..is your brothers bicycle ?
d) …….made that noise ?
e) ……..book is this ?

7. Fill in the blank with appropriate prepositions. **(5)**

a) Learn this poem….heart .
b) People are fighting ……..their rights .
c) The boys are jumping ……joy .

pdfelement

Remove Watermark Now

d) He hung the picture ……the fire place .
e) Tajinder is running …….his new dog .

8. Join each pair of sentences by using a suitable conjunction . (5)

a) The sun rises in the east. The sun sets in the west .
b) She can speak English. She cannot write English.
c) They began badly. They ended well.
d) You must take your medicine. You will not get better.
e) He failed in the examination. He did not work hard.

9.Comprehension .

A. Read the passage carefully and then answer the questions. (15)

Baloo the bear taught Mowgli the mancub everything he needed to know about the jungle . Mowgli knew how to tell if a branch was rotten before climbing on it.
He knew how to speak politely to the wild bees if he came upon a hive .He knew how to warn the water snakes in the pools before taking a dip.
Then there were the hunting calls. Mowgli had to learn to call all the creatures so he could call them if he needed their help. Each creature had a different call and Mowgli had to learn all of them.

Sometimes Bagheera the black panther came to see how Mowgli was getting on. He would lie along a branch, purring gently watching and listening .
I've been teaching him the hunting calls this morning said Baloo
I should like to hear them said Baghera .
Mowgli said Baloo in a gentle voice. Let Bagheera hear the calls that I taught you this morning .

Mowgli's face lit up. He loved showing off. Calls for which creatures? he asked. The jungle has many tongues. I know them all.

Very well, then, laughed Bagheera. Tell me how you would call the kite .Without having to think about it, Mowgli put his hands round his mouth.
A long clear sound came from his lips.
Very good said Bagheera.
Now, how about a snake?
Mowgli gave a low piercing hiss. Then he kicked his feet up and clapped his hands .He jumped onto Bagheera's back and sat drumming his heels against the glossy black skin.

1.Who taught Mowgli everything he needed to know about the jungle ?
2.Mention one of the important things he learnt. Explain why it was important.
3. Mention the person or animal who used to watch and listen to Mowgli?
4. After imitating the snakes hiss what did Mowgli do?
5. What did Mowgli do before taking a dip in the pool?

B. Fill in the blanks. (3)

1. Mowgli loved ……
2. Mowgli could tell if a branch was……
3. Bagheera was the…….

C. Find opposites for the following words from the passage. (2)

1. rudely 2. learning.

pdfelement

Remove Watermark Now

XAVIER SCHOOL, GAMHARIA

1st Term Exam 2018-19

Class : IV **Sub :-English Literature** **F.M. – 60**

I. Give meanings for the following words :- **(1*8=8)**

1) limp - 2) strange - 3) dives - 4) bonnet -
5) hazy - 6) tugs - 7) broke down - 8) tremors -

II. Write opposites for the following words :- **(1*8=8)**

1) shouted x
2) frozen x
3) pleased x
4) nephew x
5) master x
6) calm x
7) strange x
8) busy x

III. Quote from memory :-

Also write the name of the poem and poet **(8+2= 10)**

It pulls ……
……
……
……
……
……
……
……the sea.

pdfelement

IV. Reference to content :- **(4*2=8)**

1) ''With luck, we will be safe in the house."
   a) Who said these words to whom? **(1)**
   b) What were the old man and his wife doing when this line was spoken? **(2)**
   c) Name the city in which the old man lived? **(1)**
2) "And she – how is she?"
   a) Who asked these words from whom? **(2)**
   b) Who did Miss Betsey mean by "she"? **(1)**
   c) Why did the doctor not understand her? **(1)**

V. Fill in the blanks :- **(1*5=5)**

1) Miss Betsey told David's mother that she wanted to be the baby's _____.
2) My poor mother was very _____ at this strange behavior.
3) The people of the city were used to Vesuvius _____ and _____ out smoke now and then.
4) No one noticed than the sun looked _____.

VI. Answer the questions :- **(3*5=15)**

1) How did the old man know that the volcano was going to erupt?

Remove Watermark Now

2) What does the wind do to a person?
3) What did Miss Betsey do when the baby boy was born? Why do you think she did that?
4) Why did Peggotty send for the doctor?
5) The old man shouted to his wife and pulled her roughly to her feet. Why did he not speak to her more gently?

VII. Make sentences :-(minimum 8 words) (2*3= 6)

1) anxiously
2) fetch
3) climbed

pdfelement

Remove Watermark Now

XAVIER SCHOOL, GAMHARIA

1st Term Exam 2018-19

Class : IV **Sub :-General Knowledge** **F.M. – 60**

All questions are compulsory

A. Name the states to which these dance forms belongs. **(5×1=5)**

1. Garba
2. Chhau
3. Bhangra
4. Lavani
5. Bihu

B. Fill in the blanks to complete the sentences about our National flag. **(5×1=5)**

1. The prime minister of India unfurls the national flag on _____ at the Red Fort in Delhi.
2. The _____ Chakra in the middle of the white band is the wheel of law.
3. The ratio of the width to the length of the flag is _____.
4. The design of our National flag was adopted by the constituent assembly of India on _____.
5. We must say _____ when we salute our National flag.

C. Write the name of places to which these centres of pilgrimage belong to. **(10×1=10)**

1. Famous for the Jagannath Temple and Ratha Yatra.
2. The birthplace of Lord Krishna.
3. Guru Gobind Singh created the Khalsa here.
4. The Golden Temple is situated here.
5. An important Jain pilgrimage centre in Karnataka.
6. Prayag and Sangam are the other names of this place.
7. The Kingdom of Lord Krishna in the west.
8. The Dargah of Khwaja Moinuddin Chisti is here.
9. This place in Bihar is one of the most important Buddhist pilgrimage centres.
10. The mortal remains of St Francis Xavier that are kept here make this an important pilgrimage place for Christians.

D. Fill in the boxes with the appropriate letters to name the river. **(5×1=5)**

City	River
1. Tokyo	S __ __ __ D __
2. Cairo	__ __ L __
3. Lahore	R ___ ___I
4. Kolkata	H__ __ G __ __ __
5. Delhi	Y __ __ __ __ A

pdfelement

Remove Watermark Now

E. The words in the following proverbs have been jumbled. Rewrite them correctly. **(8×2=16)**

1. light make many hands work.
2. trees money doesn't on grow
3. seldom dogs bite barking
4. play no jack and work all a boy dull makes.
5. ears have walls.
6. will a way where there's a there's.
7. steady the race wins and slow
8. comes tomorrow never

F. Match the followings: **(10×1=10)**

1. Mowgli	(a) Herge
2. Winnie –the –Pooh	(b) Walt Disney
3. Tintin and Snowy	(c) Ustad Amjad Ali Khan
4. Phantom	(d) Bankim Chandra
5. Mickey, Pluto and Donald	(e) Rudyard Kipling
6. Nirmala	(f) Vishnu Vaman Shirwadkar
7. Anandamath	(g) A.A.Milne
8. The Guide	(h) R.K.Narayan
9. Vishakha	(i) Lee Falk
10. A Famous Sarod player who	(j) Prem chand receive the Padma Vibhusan in 2001

pdfelement

G. Draw and colour the National Flag and write the significance of each colour. **(5)**

H. Current affairs: **(2×2=4)**

1. Write the names of any '2' IPL T-20 cricket team
2. When is International Yoga Day celebrated?

Remove Watermark Now

XAVIER SCHOOL, GAMHARIA

1st Term Exam 2018-19

Class : IV **Sub :-Hindi Language** **F.M. – 60**

1.निम्न शब्दों के लिंग बदलो :- 5

(क) मालकिन (ख) चाचा (ग) कवयित्री (घ) मालिन (ड) बालिका

2. निम्न शब्दों को उचित कॉलम में लिखें: 15

महात्मा गाँधी, पेड़, चाँद, प्यार, होली, मिठास, अफ्रीका, ताजमहल, सरदी, सुगंध,
शहर, छात्र, वीरता, देश, फल

व्यक्तिवाचक	जातिवाचक	भाववाचक

pdfelement

3.उद्देश्य तथा विधेय अलग-अलग करके लिखें :- 5

(क) मैं चौथी कक्षा में पढ़ता हूँ |
(ख) दीपावली दीपों का त्यौहार है |
(ग) गंगा एक पवित्र नदी है |
(घ) शेर जंगल का राजा है |
(ड) दादा-दादी बूढ़े हो गये हैं |

4.वर्ण-विच्छेद करें:- 5

(क) अमेरिका-
(ख) धोबी -
(ग) जेठानी-
(घ) बालक -
(ड) पुजारी -

5.खाली स्थान भरें:- 5

(क) हिन्दी _____लिपि में लिखी जाती है|

Remove Watermark Now

(ख) _____भारत की राजधानी है |

(ग) गंगा एक पवित्र नदी है|

(घ) हिन्दी हमारी _____है|

(ड) भाषा को शुद्ध रूप से बोलने और लिखने के नियम को _____कहते है |

6.लिंग किसे कहते है? इसके कितने भेद हैं? **2**

7. संज्ञा किसे कहते है?संज्ञा के तीनों भेद का एक-एक उदहारण लिखें| **2**

8.वाक्य किसे कहते हैं? वाक्य के कौन-कौन से अंग है? **2**

9. शब्द की परिभाषा लिखें| इसके कितने प्रकार होते हैं? **2**

10. वर्ण किसे कहते है? वर्णों का क्रमबद्ध समूह क्या कहलाता है? **2**

11. इन शब्द समूहों से सार्थक वाक्य बनायें:- **5**

(क) उडाएँ आओ पतंग |

(ख) है मेरी बीमार गुड़िया |

(ग) त्योहार दीपावली का दीपों है |

(घ) बूढ़े गए हो दादा-दादी है |

(ड) कक्षा चौथी में हूँ पढ़ता |

12.वाक्यों में रेखांकित शब्दों का संज्ञा-भेद बताएं:- **5**

(क) <u>लता मंगेशकर</u> एक प्रसिद्द गायिका हैं |

(ख) <u>लालकिला</u> भारत की शान है |

(ग) <u>होली</u> रंगों का त्योहार है |

(घ) यह मेरी <u>पुस्तक</u> है |

(ड) फूल बहुत <u>सुन्दर</u> है |

13. अनुच्छेद लेखन:- (६० से ८० शब्दों में लिखें)। **5**

कंप्यूटर और मैं

pdfelement

Remove Watermark Now

XAVIER SCHOOL, GAMHARIA

1st Term Exam 2018-19

Class : IV **Sub :-Hindi Literature** **F.M. – 60**

1. □□□□□□□□□ □□ □□□□□ □□□□- **(5)**

I. □□□□□ □□□ □□ □□ □□□□□□ □□ □□□□□ □□ □□□□ □□ ?

II. □□□□ □□□□□ □□□□ □□ □□□□ □□□ □□ ?

III. □□ □□□□□ □□□□ □□□□□ □□□ □□ ?

IV. □□□□ □□□□ □□□□□ □□□□□□ □□ ?

V. □□□□ □□□ □□□□ □□□□□ □□□□ □□ ?

2. □□□ □□ □□□□□□ □□□ □□ □□□ □□□□ □□□□□ □□□□□ □□□□ □□□ **–** **(6)**

(□□□□□□□□**,** □□□□□□□□**,** □□□□**,** □□□□**, 15** □□□□□ **,** □□□ **)**

I. □□□□□□ □□□□□□□□□□ □□ □□□□ □□ □□□ ---------- □□ l

II. □□□□□□□ □□ ---------- □□ □□□□□ □□□□□□ □□□ l

III. ---------- □□□ □□□□□ □□□□□□□ □□ □□□□□ □□□□ □□ l

IV. ---------- □□□ □□ □□□□ □□ - □□□□□□□ l

V. □□□□□□□□□ ---------- □□ □□□ □□□□□ □□□□□□□□□□□□ □□ □□□□ □□ □□□□□□□ □□ □□□□□□□ □□ □□□□□□ □□□ l

VI. ---------- □□□ □□ □□□□ □□ □□□□□□□ □□ □□□□□□□ l

3. □□ □□□□□□ □□ □□□□□□□□□ □□□□ □□□□ **–** **(4)**

I. □□□□□ II. □□□□ III. □□□□□□ IV. □□□□□□

4. □□□□□ □□□□ □□□□ **–** **(4)**

I. □□□□□□ II.□□□□□ III.□□□□ IV. □□□

5. □□□ □□ □□□□□□□ □□ □□□ □□ □□□□ □□□□ **–** **(5)**

I. □□□□ □□ □□□ □□ ----------

II. □□□□ □□□□□ □□ ----------

III. □□□ □□□□ □□ ----------

IV. □□□□□□ ----------

V. □□□□□□□ **----------**

6. □□□ □□ □□□□□□□□ □□ □□□□□ □□□□ **–** **(18)**

pdfelement

Remove Watermark Now

□. □□□□□ □□ □□□□□ □□□□□ □□□ □□□□□ □□□ □□□ ?
□. □□ □□□□□□ □□ □□□ □□□□ □□□□□ □□□□ □□□□□ □□□ ?
□. □□□ □□ □□□□□□□ □□ □□□□□□□ □□ □□□□ □□□ □□ ?
□. □□□□□□ □□□□□□□□□ □□ □□□□ □□ □□ □□□ □□□ □□ ?
□. □□□□□ □□ □□□□□ □□ ?
□. □□□□□□ □□□□□□□□□ □□ □□□□ □□ □□□ □□□□ □□□□□ ?
7. □□□□□ □□ □□ □□□□□□□□□ □□ □□□□ □□□ **–**
(6)
□□□□□□ □□□□ ----------

---------- □□□□□ 1
8. □□□ □□ □□□□□□ □□□□□□ □□ □□□ □□□□ □□□□□□ □□□□□ □□□□
– **(4)**
□) □□□□□□□□ □) □□□□□□ □) □□□□ □) □□□
9. □□□ □□ □□□□□□□□ □□ □□□□□ □ □□ □ □□□□□□□ □□□ □□□□ **–**
(8)
□) □□□ □□ □□□□ □□ □□□ □□□ □□□□ □□□□ □□□□ ?
□) □□□□□□□□ □□ □□□□□ □□□□□ □□ □□□ □□□ □□□□ – □□□□ □□□□
□□□□ ?

pdfelement

Remove Watermark Now

XAVIER SCHOOL, GAMHARIA

1st Term Exam 2018-19

Class : IV **Sub :-Mathematics** **F.M. – 60**

All questions are compulsory

A. Fill in the blanks: **(5×1=5)**

1. _____×1=2845
2. 27891 ×_____=0
3. 1kg= _____gm.
4. Which is smaller 37 or XXXV? _____
5. Dividend = Divisor × _____+ Remainder.

B. Answers the followings questions: **(10×2=20)**

1. In all, how many symbols are used in Roman systems?
2. At most, how many times can a symbol be repeated in Roman system?
3. Define Order property of multiplication? Give examples.
4. Write each of the following in Roman numerals:
   (a) 5 (c) 37
   (b) 24 (d) 40
5. Write the Hindu-Arabic numerals for each of the following:
   (a) IX (c) XXVI
   (b) XIII (d) XXXIX
6. Fill in the blanks, using <, = or >
   (a) XXXVIII_____ 37
   (b) XIX_____ 21
   (c) XXIV_____ 26
   (d) XVIII_____ 18
7. Find the product. 831 X 300.
8. Divide 2742 ÷ 6
9. Find the product: 45×45= ?
10. In a division, remainder is always _____ than the divisor.

C. Solve: **(10×3=3)**

1. Multiply 2039 by 364
2. Find the product: 992 × 998.
3. Round off the following numbers to the nearest tens:
   (a) 397 (b) 13,528
4. Round off the following numbers to the nearest hundreds:
   (a) 816 (b) 5,982
5. Round off the following numbers to the nearest thousands:
   (a) 8,396 (b) 46,637
6. Divide and find the quotient and the remainder:
   1954 ÷ 7
7. A transistor costsRs. 1,642. Find the cast of 95 such transistors?

pdfelement

Remove Watermark Now

8. A computer operator can compose 8,314 words in a day. How many words will he compose in 4 months?
9. The weight of 8 boxes is 144 kg. What is the weight of one box?
10. There are 280 students. They are divided equally into 4 sections. How many students are there in each sections?

D. Answer the following question: (2×2.5=5)

1. In a division, divisor = 100, quotient = 25 and remainder = 75, find the dividend.
2. Estimate the sum (623+128) to the nearest 100. Also, find the actual sum.

pdfelement

Remove Watermark Now

XAVIER SCHOOL, GAMHARIA

1st Term Exam 2018-19

Class : IV **Sub :-Moral Science** **F.M. – 60**

I. Fill in the blanks **(5)**

a) Atul has broken his mothers favourite vase .He is sure his mother will be ……..… Atul is feeling…… .

b) Rishab had a wonderful birthday with family and friends he was…….. .

c) Arun won a new phone as a prize. Raj is ……. Of Arun's luck .

d) Annas best friend is moving to another city. Anna is feeling ……. .

II. How do these people help us. **(10)**

1. Plumber
2. Nurse
3. Teacher
4. Gardener
5. Electrician

pdfelement

XAVIER SCHOOL, GAMHARIA

1st Term Exam 2018-19

Class : IV **Sub :-Moral Science** **F.M. – 60**

I. Fill in the blanks **(5)**

a) Atul has broken his mothers favourite vase .He is sure his mother will be ……..… Atul is feeling…… .

b) Rishab had a wonderful birthday with family and friends he was…….. .

c) Arun won a new phone as a prize. Raj is ……. Of Arun's luck .

d) Annas best friend is moving to another city. Anna is feeling ……. .

II. How do these people help us. **(10)**

1. Plumber
2. Nurse
3. Teacher
4. Gardener
5. Electrician

Remove Watermark Now

III. Answer the following questions. (3x 6 = 18)

1. What can you do to make your class a happy place to be in?
2. What do you think you would do to make your teacher feel cared for?
3. How did you feel when you had to work while others went out to play?
4. When does your teacher feel disappointed?
5. Where does love begin?
6. How do you feel when you make someone happy?

IV. Write a prayer for your family. **(6)**

V. Write a prayer asking God to make you a little light, A little flower and a little song. **(6)**

VI. Complete these sentences . (10)

1. My teacher feels happy when……
2. My teacher feels angry when……..
3. My teacher feels surprised when…….
4. We feel irritated when ……..
5. We feel hurt when…….

VII. Draw and colour a feeling star (5)

pdfelement

III. Answer the following questions. (3x 6 = 18)

1. What can you do to make your class a happy place to be in?
2. What do you think you would do to make your teacher feel cared for?
3. How did you feel when you had to work while others went out to play?
4. When does your teacher feel disappointed?
5. Where does love begin?
6. How do you feel when you make someone happy?

IV. Write a prayer for your family. **(6)**

V. Write a prayer asking God to make you a little light, A little flower and a little song. **(6)**

VI. Complete these sentences . (10)

1. My teacher feels happy when……
2. My teacher feels angry when……..
3. My teacher feels surprised when…….
4. We feel irritated when ……..
5. We feel hurt when…….

VII. Draw and colour a feeling star (5)

Remove Watermark Now

XAVIER SCHOOL, GAMHARIA

1st Term Exam 2018-19

Class : IV **Sub :-Social Studies** **F.M. – 60**

A. Fill in the blanks- **(1x10=10)**

1) _____ is the smallest continent on the Earth.
2) _____ ocean is the deepest of all the oceans.
3) Polar region has_____ deserts.
4) Gobi Desert is in _____.
5) There are_____ major sub direction.
6) A map without a scale is called a _____.
7) Mountains and highlands are shown in_____ colour in the map.
8) The entire year is divided into_____ seasons.
9) BCE is also used in place of _____.
10) _____ is the last month according to Saka Calendar.

B. Match the following- **(1x5=5)**

1) The busiest ocean of the world	Africa
2) Kalahari desert	Atlas
3) Blue	The Atlantic ocean
4) A book of map	Plains
5) Green water	bodies

C. Write true or false- **(1x5=5)**

1) The equator experiences six months of daylight during summer-
2) Pacific ocean is the largest of all the oceans-
3) America was discovered by Columbus in 1492 A.D.-
4) Nile valley plain is situated in Brazil-
5) The study of maps is called geography-

D. Name the following- **(1x5=5)**

1) A map showing physical features like mountains, plateaus, rivers etc. is called a –
2) Plateaus are also called-
3) The domain of the Earth consisting of water is called-
4) The domain of the air that surrounds the earth is called-
5) The annual movement of the Earth around the sun is called-

E. Define the following- **(1x5=5)**

1) Rotation-
2) Lithosphere-
3) Habitation-
4) Leap year-
5) Cartography-

F. Answer the following questions in brief- **(2x5=10)**

1) What is a scale?
2) What is an oasis?
3) What is biosphere?

pdfelement

Remove Watermark Now

4) Name the calendar which is internationally the most popular civil calendar?
5) What is the direction of rotation of the Earth?

G. Answer the following questions in detail- (4x5=20)

1) What do you mean by hydrosphere? What is the importance of hydrosphere?
2) Distinguish between a mountain and a plateau?
3) Describe the three types of maps?
4) Give the main effects of the Earth's revolution?
5) What is the importance of atmosphere? Explain it.

pdfelement

Remove Watermark Now

XAVIER SCHOOL, GAMHARIA

1st Term Exam 2018-19

Class : IV **Sub :-Sanskrit** **F.M. – 60**

1. □□□□□□□□□□□□□□ □□□□□□ □□□□□□ □□□□ –
(6)

□) □□□□□ - ---------- □) □□□□□□□□- ----------

□) □□□□□ - ---------- □) □□□□□□□ - ----------

□) □□□□□□ - ---------- □) □□□□□ - ----------

2. □□□□ □□□□□□□□□□□ □□□□□ □□□□□□□□□ □□□□□-
(3)

□) □□□□□□ ----------l (□□□□□ / □□□□□□□)

□) □□:----------l(□□□□□ / □□□□)

□) □□□□ ----------l(□□□□ / □□□□)

□) □□□: ----------l(□□□□ / □□□□)

□) □□□□□ ----------l (□□□□□□□ / □□□□□)

□) □□□:----------l (□□□□ / □□□□□)

3.□□□□□□□□□ □□□□□ □□□□□ **–**
(5)

□) □□□□□ □□□□

□) □□□□ □□□□□□□□□

□) □□□□□□ □□□□□

□) □□□□□□ □□□□

□) □□□□□□□ □□□□□□

4.□□□□□□**-** □□□□□□□□□□□ □□□□□ □□□□ **–**□□□□ □□□□ **–**
(4)

□□□: □□□□□□ □□□□□ □□ : □□□ □□□: □ □□□□ □□□□□□:

□□□□□□ □□□□□□□□□□□

□) ---------- ----------

□) ---------- ----------

□) ---------- ----------

□) ---------- ----------

5.□□□□**-**□□□□□□□ □□□□□**-**
(5)

pdfelement

□) □□□□□□□ - □) □□□□□□□ - □) □□□□□□- □) □□□□□: -
□) □□□□: -

6. □□□□□□□ □□□□ □□□□□ □□□□□□-

(4)

□) □□□□□□ - □) □□ □□□□□ -
□) □□□□□□ - □) □□□□□□□ -
□) □□□□□ - □) □□□□□□ -
□) □□□□□□□ - □) □□□□□ -

7.□□□□□ □□□□□□□ □□□□□□ **-**

(6)

□) □□+□ +□□+□ = ...
□) □□+□+□□+□□+□+□□+□ = ...
□) □+□□+□□+□+□□ = ...
□) □□+□+□□+□+□□+□ = ...
□) □□+□+□□+□□+□: = ...
□) □□+□+□□+□+□□+□ = ...

8.□□ □□□□□□□ □□ □□□□□□□ □□□□□□ **-**

(6)

□□□□□□ □□□□□□□

□) □□□□□ ----------
□) □□□□ ----------
□) □□□□□: ----------
□) □□□□: ----------
□) □□□□□ ----------
□) □□□□□□□□ ----------

9.□□□□□□□□□□□ □□□□□□□□□□ □□□□□□ □□□□ □□□□□□ **-**

(10)

□) □□□□□: □□□□□□□ 1
□) □□□□□: □□□□□□ 1
□) □□□□□ □□□□□□ 1
□) □□□: □□□□□ 1
□) □□□□□□□ □□□□□□□□ 1

10.□□□□□□□□□□□□ **: -**

(2)

□) □□+□□ +□ = ... □) □□ +□□+□ = ...
□) □□+ □□ +□ = ... □) □□+□□+□ = ...

11.□□□□□□□ □□□□□□□□□ □□□□□□ □□□□□□ **-**

Remove Watermark Now
pdfelement

Remove Watermark Now

□) □) □)

□) □) □)

12. □□□□□□ □□□□□□□□ □□□□□ □□□□ **–**

(6)

□) □) □)

pdfelement

□) □) □)

Remove Watermark Now

XAVIER SCHOOL, GAMHARIA

1st Term Exam 2018-19

Class : IV **Sub :-Science** **F.M. – 60**

Do not copy the questions.

I. Name the following: **(1x5=5)**

1) The first part of the alimentary canal.
2) Digestive juice produced by liver.
3) We should drink plenty of this liquid every day.
4) The third set of molars.
5) Flat broad part of a leaf.

II. Fill in the blanks : **(1x5=5)**

1) Large intestine is also known as -----
2) ----- is the main organ of the excretory system.
3) A plant has two main parts ------- and -------
4) We get rubber from the ------ of rubber tree.
5) Plants prepare their food in the form of simple sugar or ------.

III. State True or False. **(1x5=5)**

1) Plants release carbon di oxide during transpiration.
2) Small intestine is a long, coiled tube.
3) Bile is produced by food pipe.
4) Egestion is the process of taking food into the body through mouth.
5) Enamel is the hard outer covering of a tooth.

pdfelement

IV. Give one example for each : **(1x5=5)**

1) A storage root.
2) A storage stem.
3) A flower bud used to cure tooth ache .
4) A digestive organ.
5) A roughage.

V. Match the following : **(1x5=5)**

Column I	Column II
1) Drying	a. Excretion
2) Milk teeth	b. Oldest method of preservation
3) Trunk	c. 20 in number
4) Kidneys	d. Sunlight
5) Photosynthesis	e. Tree

Remove Watermark Now

VI. Complete the concept map. **(1x5=5)**

DIGESTION

↓

Mouth ⇨ ⇨ ⇨ ⇨ ⇨

------- ------- ------- ---------- ----------

VII. Define the following terms: **(1x5=5)**

1) Digestion
2) Photosynthesis
3) Transpiration
4) Excretion
5) Constipation

VIII. Distinguish between: **(2x3=6)**

1) Urinary bladder and stomach
2) Chlorophyll and iodine
3) Taproot and fibrous root

IX. Short answer questions **(2x2=4)**

1) Why is a leaf called the food factory of plant?
2) What is the use of the digestive system?

X. Long answer questions: **(3x5=15)**

1) How are plants useful to us?
2) Why should we chew our food well?
3) Draw a well labelled diagram of a leaf.

pdfelement